Determining Shape Transformation Name:

Determine if the shape is translating (slide), rotating (turn) or reflecting (flip).

1)

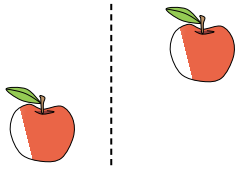

2)

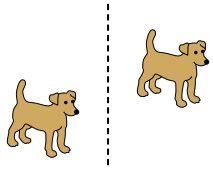

3)

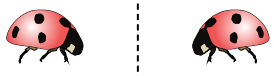

4)

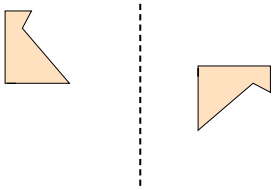

5)

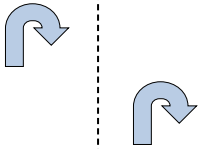

6)

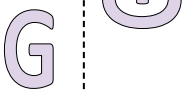

7)

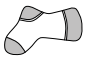

8)

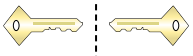

9)

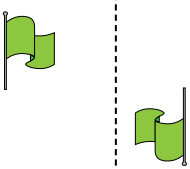

10)

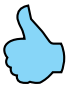

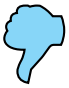

11)

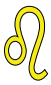

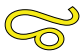

12)

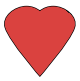

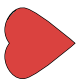

13)

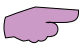

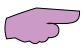

14)

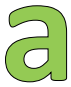

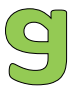

15)

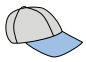

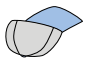

Answers

1. _____
2. _____
3. _____
4. _____
5. _____
6. _____
7. _____
8. _____
9. _____
10. _____
11. _____
12. _____
13. _____
14. _____
15. _____

1-10	93	87	80	73	67	60	53	47	40	33
11-15	27	20	13	7	0					

Determining Shape Transformation Name: **Answer Key**

Determine if the shape is translating (slide), rotating (turn) or reflecting (flip).

1)

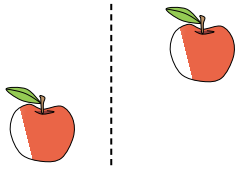

2)

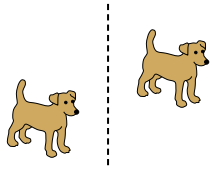

3)

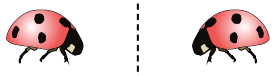

4)

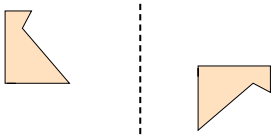

5)

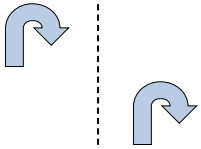

6)

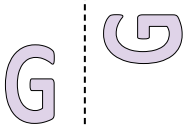

7)

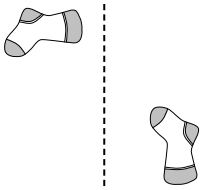

8)

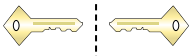

9)

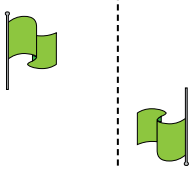

10)

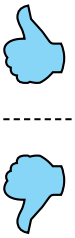

11)

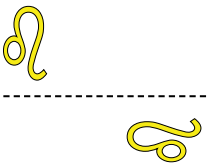

12)

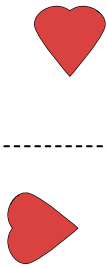

13)

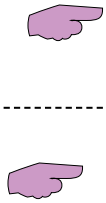

14)

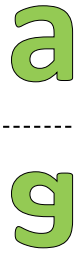

15)

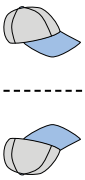

Answers

1. translating
2. translating
3. reflecting
4. rotating
5. translating
6. rotating
7. rotating
8. reflecting
9. rotating
10. reflecting
11. rotating
12. rotating
13. translating
14. reflecting
15. reflecting

1-10	93	87	80	73	67	60	53	47	40	33
11-15	27	20	13	7	0					